Fractions Worksheet Name _____

Write the fraction that indicates which of the shapes are shaded.

1)

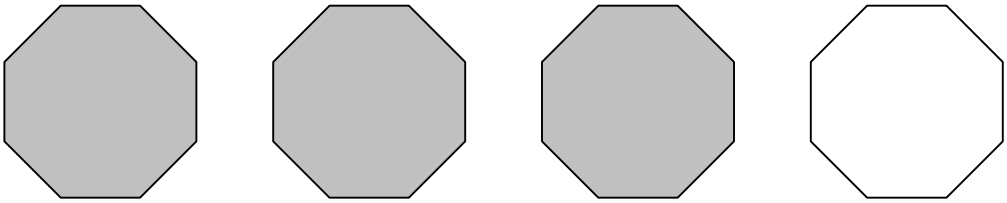

Answer _____

2)

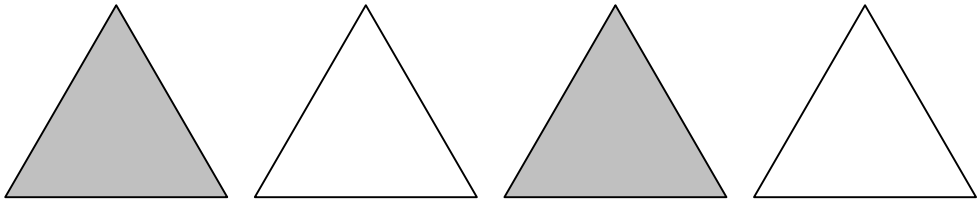

Answer_____

3)

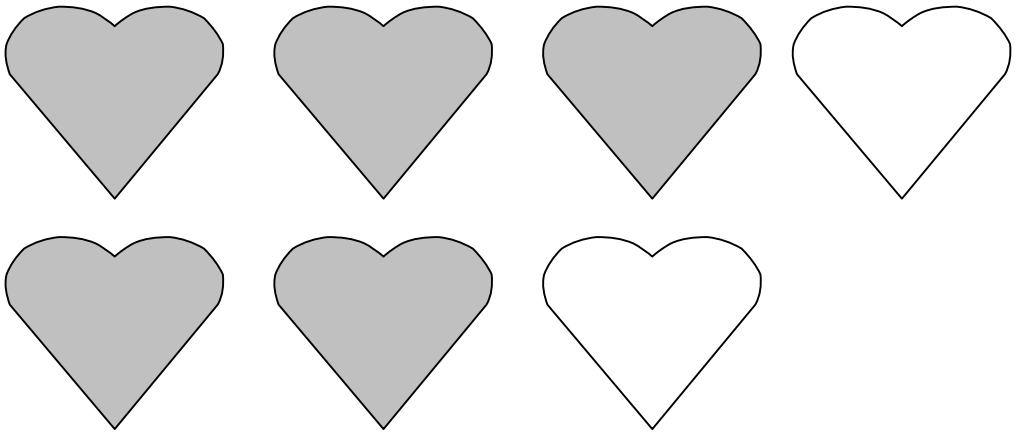

Answer_____

4)

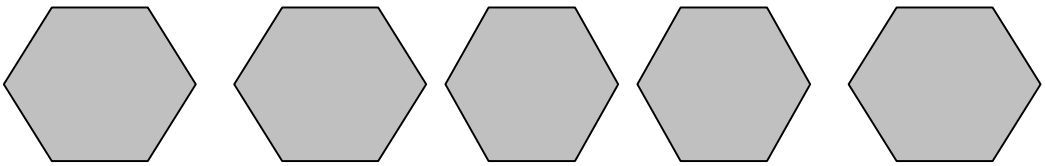

Answer_____

5)

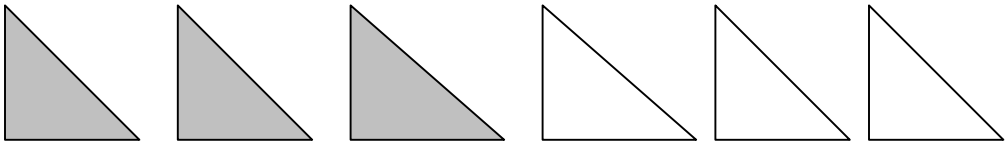

Answer _____

Shade the parts indicated by the fraction

6) 1/4

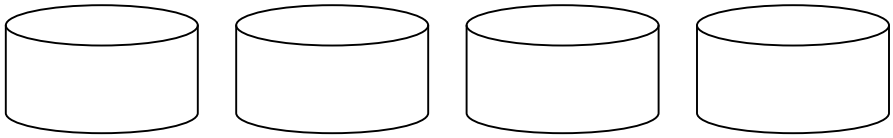

7) 5/6

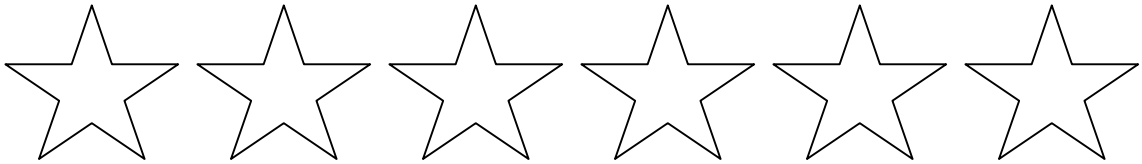

8) 1/2

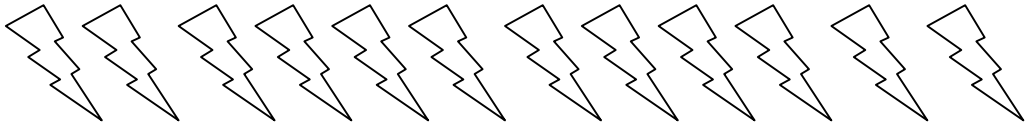

9)

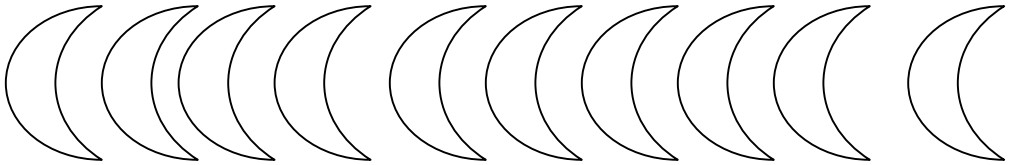

3/10

10) 5/8

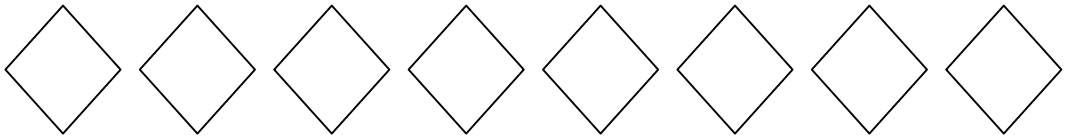

Fractions

Review sheet

Name _____

Write the fraction that indicates which part of the whole figure is shaded.

1)

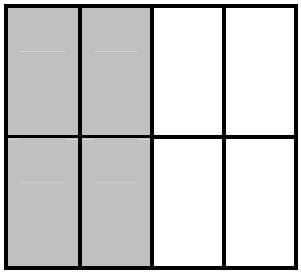

Answer- _____

2)

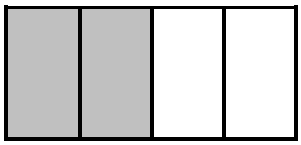

Answer- _____

3)

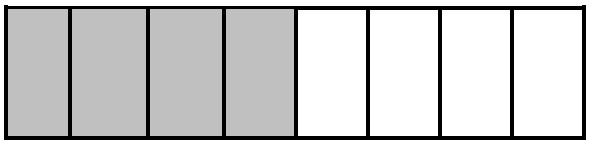

Answer- _____

4)

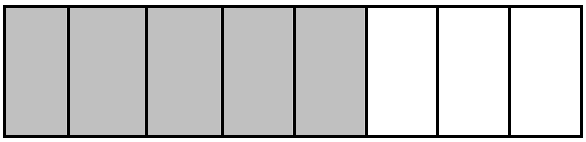

Answer- _____

5)

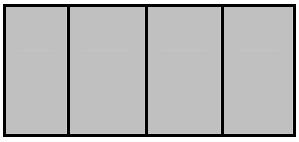

Answer- _____

6)

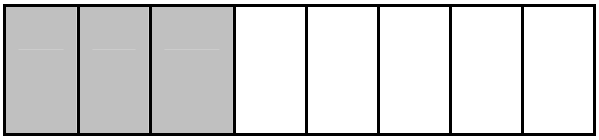

Answer- _____

7)

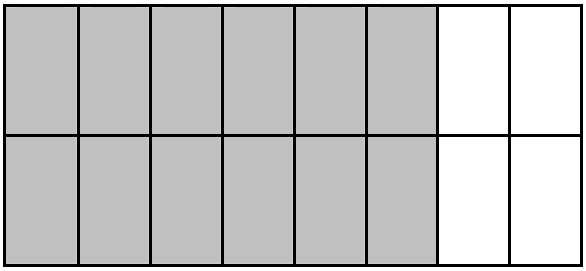

Answer- _____

8)

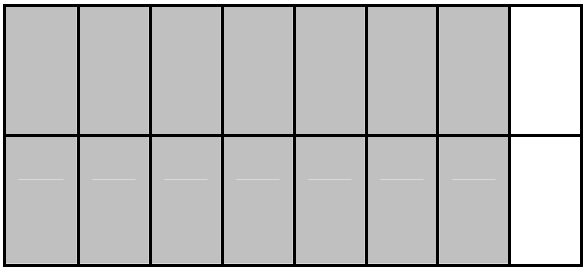

Answer- _____

9)

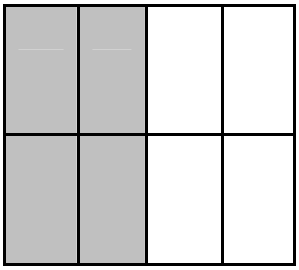

Answer- _____

10)

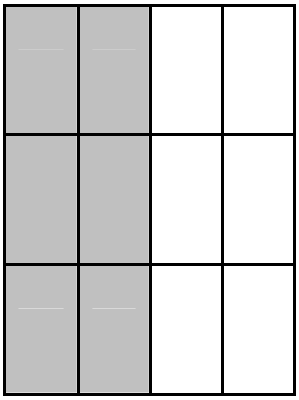

Answer- _____

Shade the parts indicated by the fraction

11

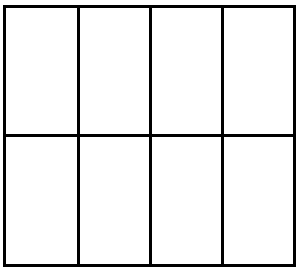

) 5/8

12) 7/8

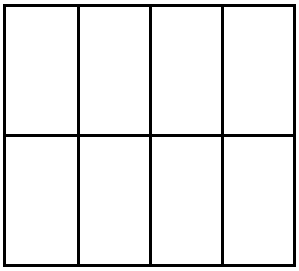

13) 1/2

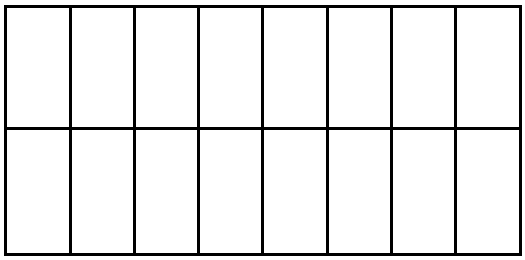